Citizen Science eyeChallenge

Explain what each of these photos represents. You may write your explanation or hold a class discussion. If you write your explanation, use complete sentences, proper spelling and grammar, and appropriate punctuation.

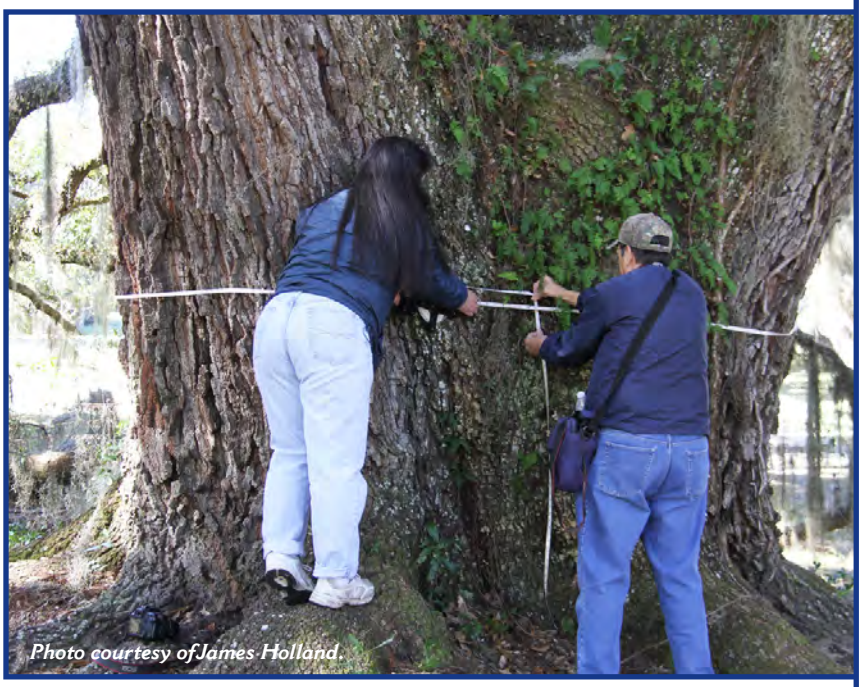

Photo courtesy of James Holland.

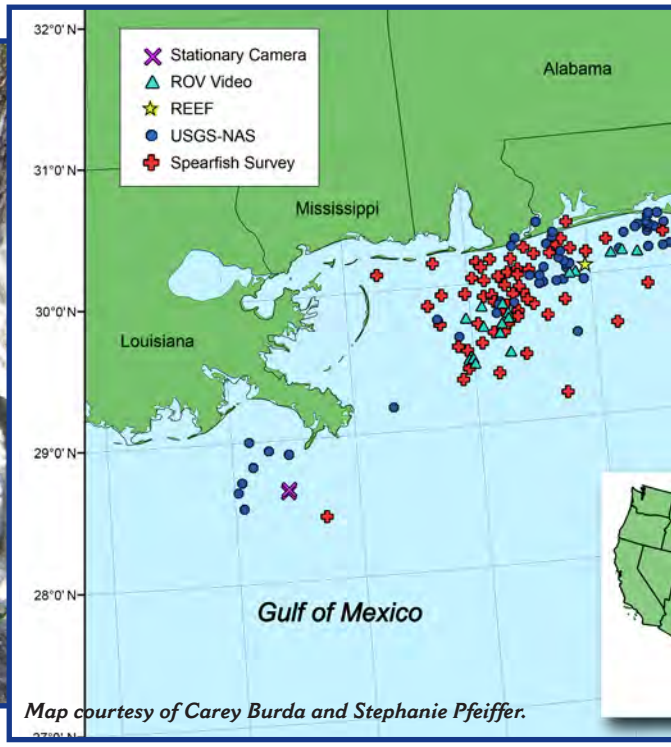

Map courtesy of Carey Burda and Stephanie Pfeiffer.

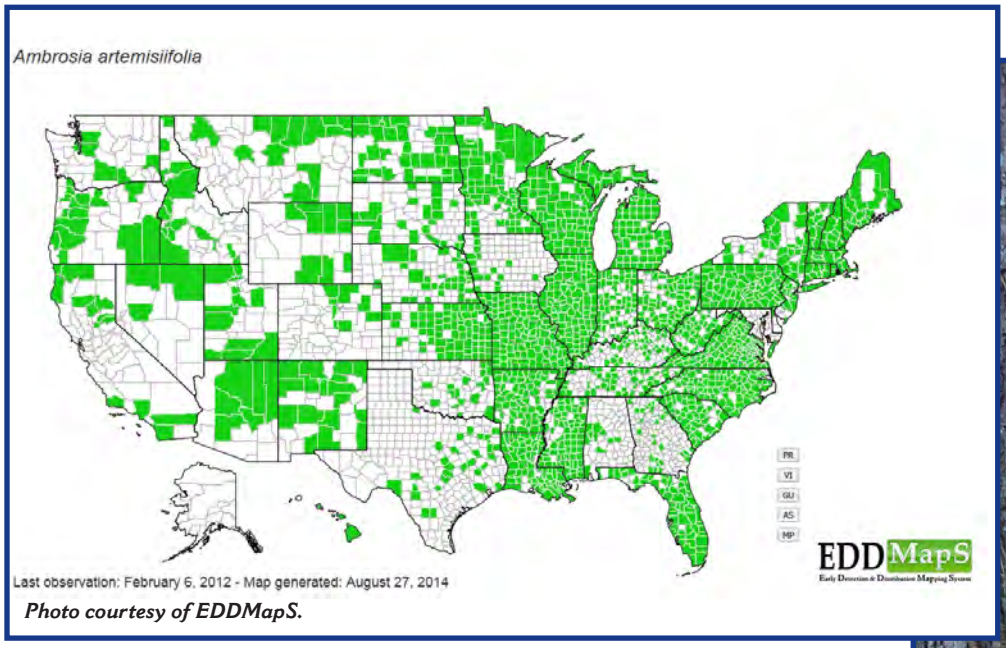

Photo courtesy of EDDMapS.

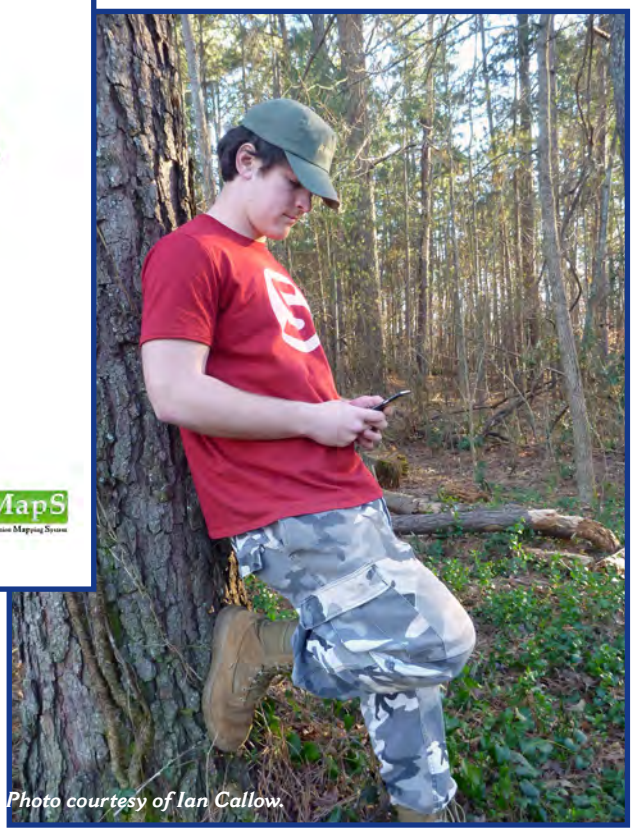

Photo courtesy of Ian Callow.

Citizen Science eyeChallenge

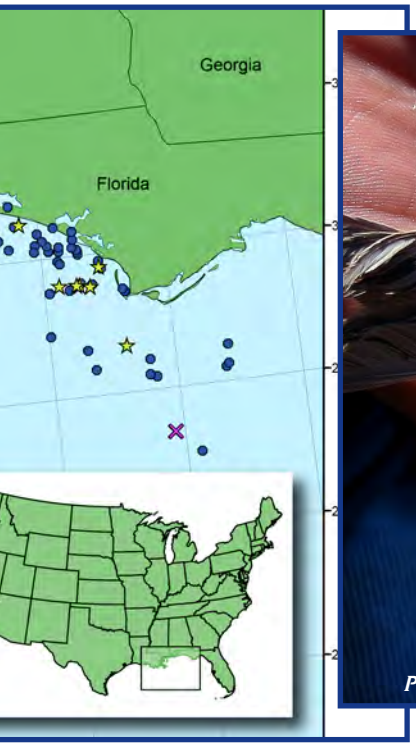

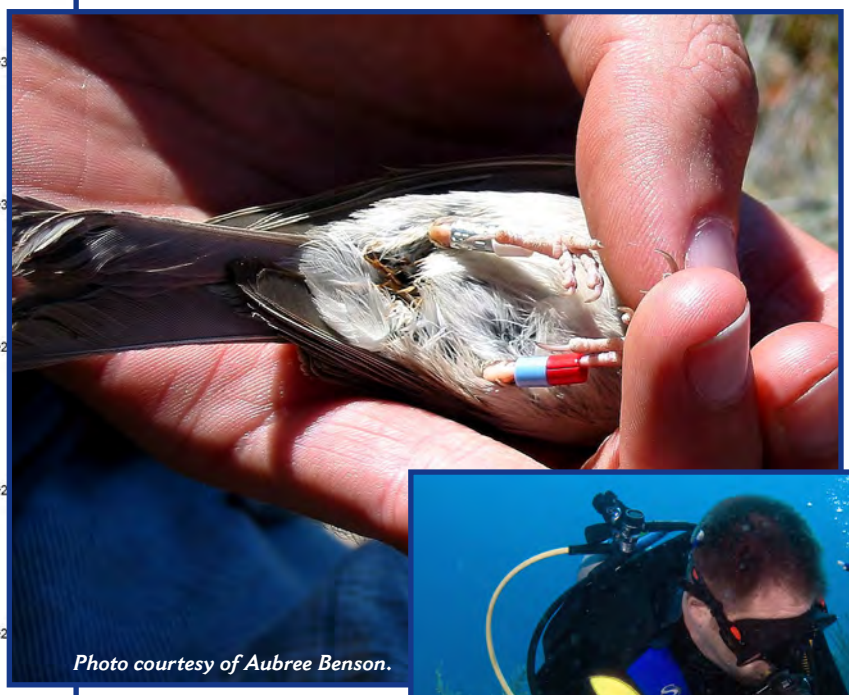

Photo courtesy of Aubree Benson.

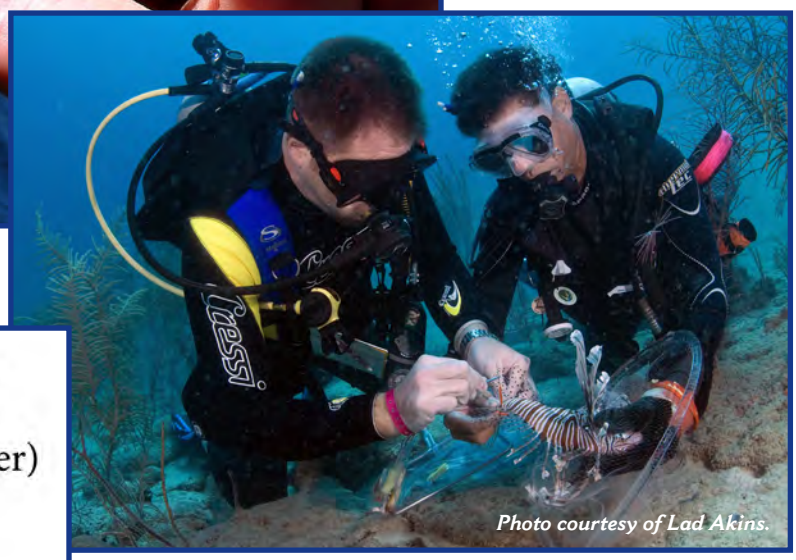

Photo courtesy of Lad Akins.

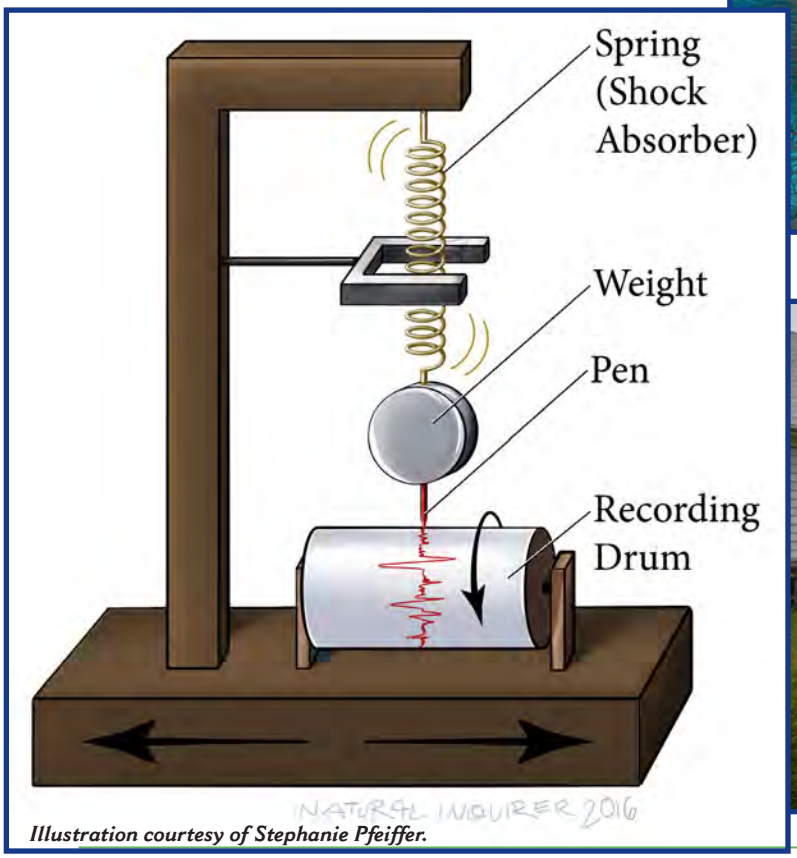

Illustration courtesy of Stephanie Pfeiffer.

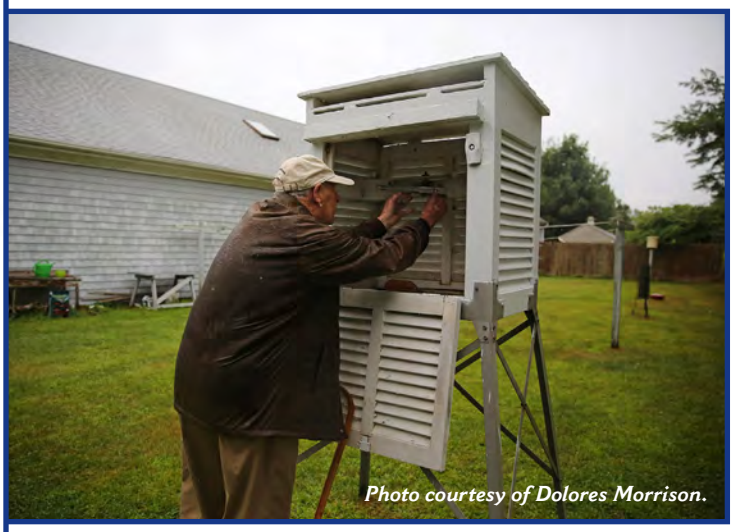

Photo courtesy of Dolores Morrison.